Count the money in each purse.

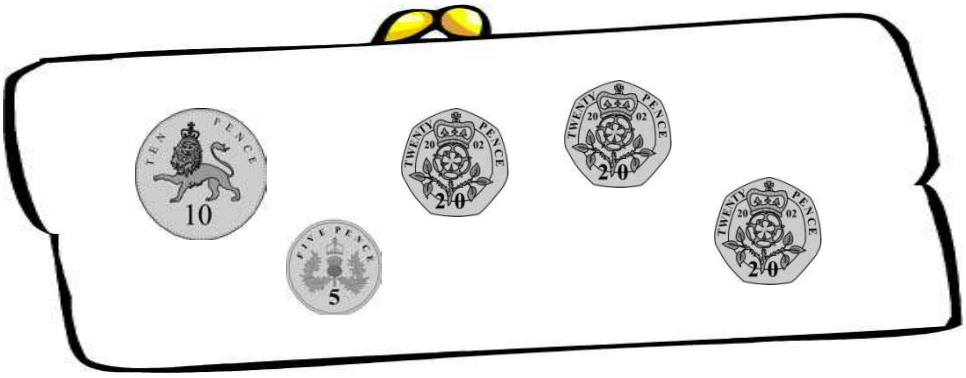

p

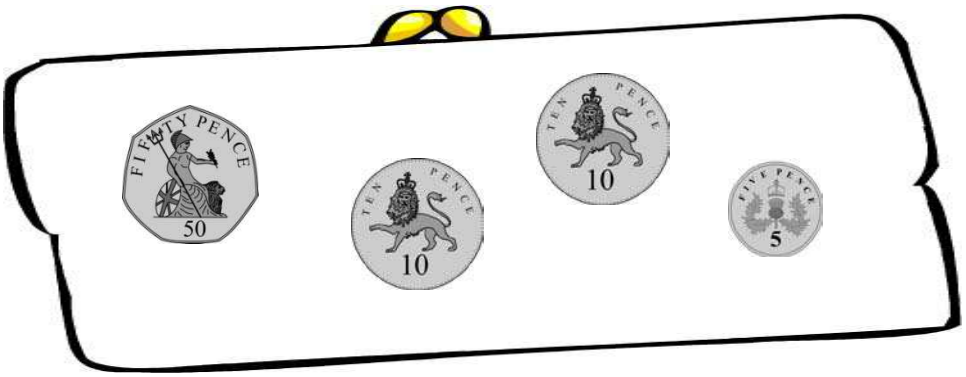

p

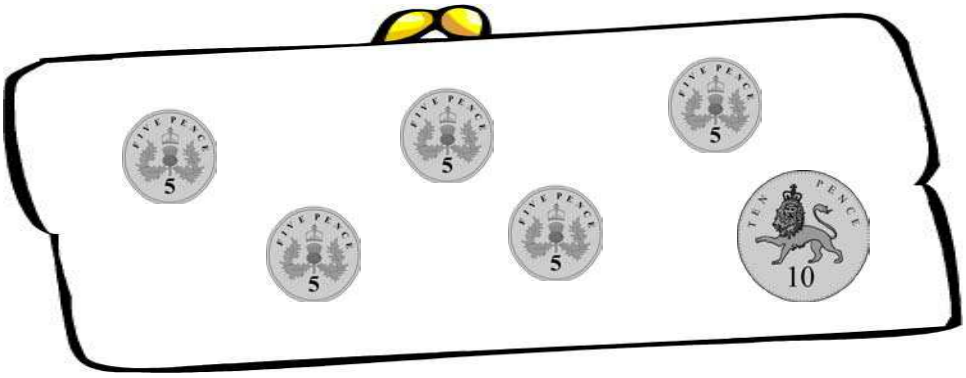

p

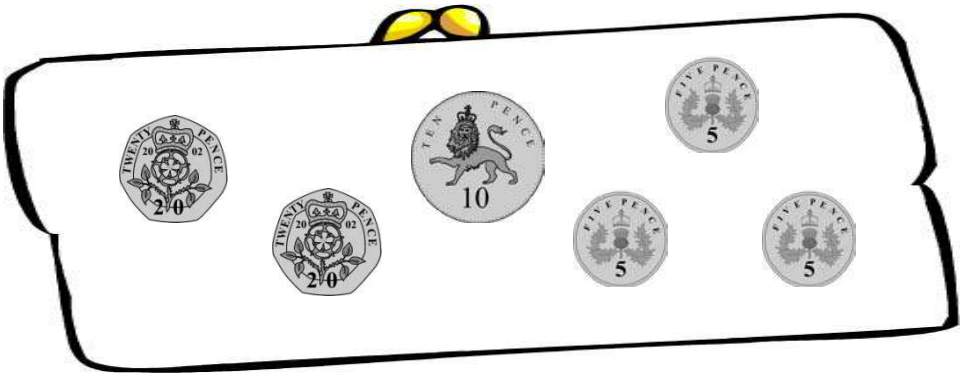

p

Count the money in each purse.

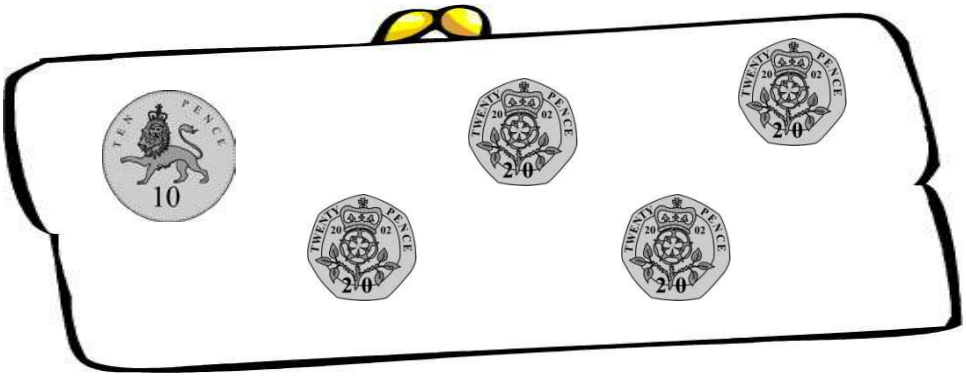

p

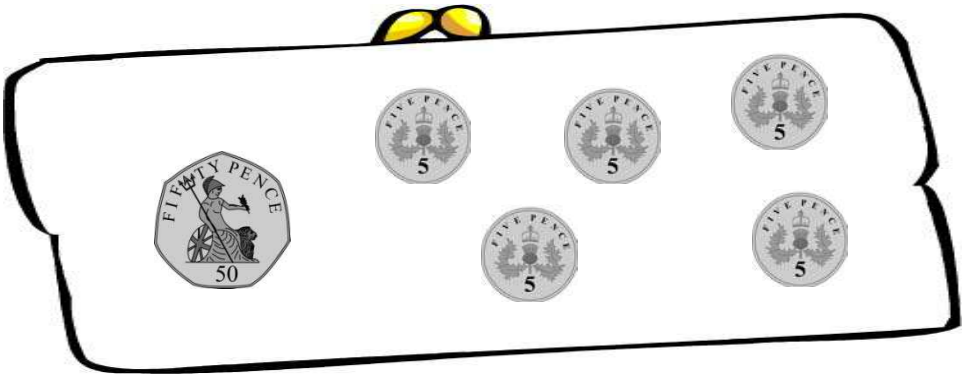

p

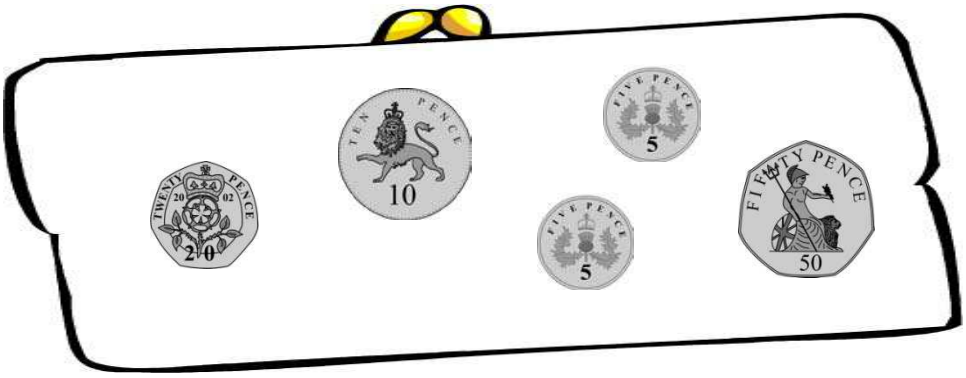

p

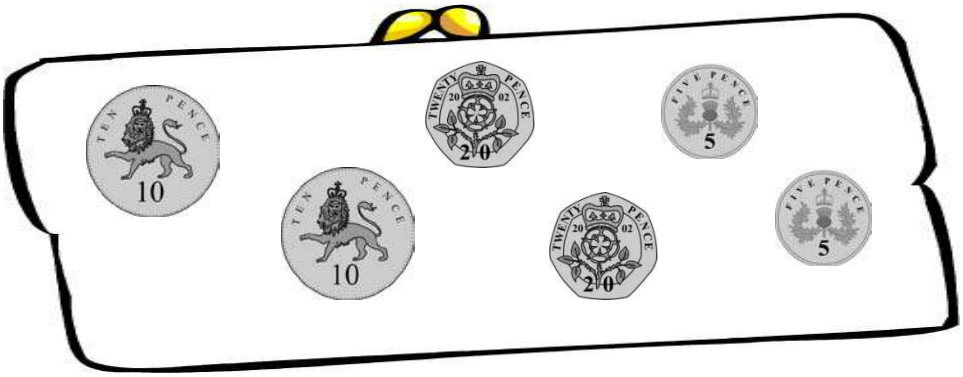

p

Count the money in each purse.

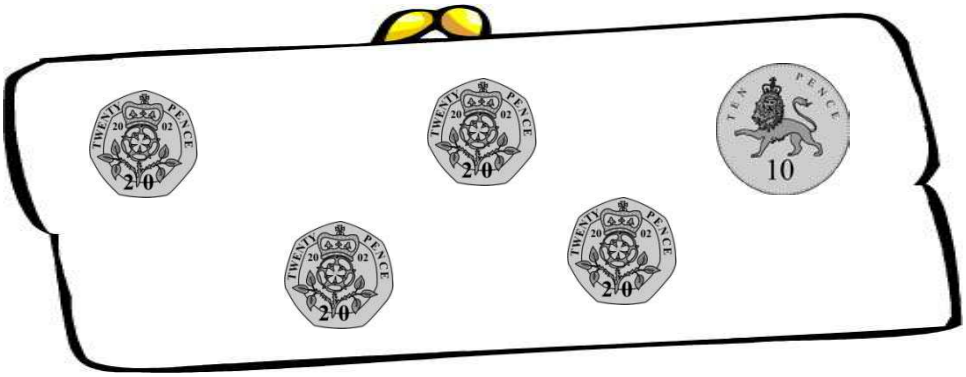

p

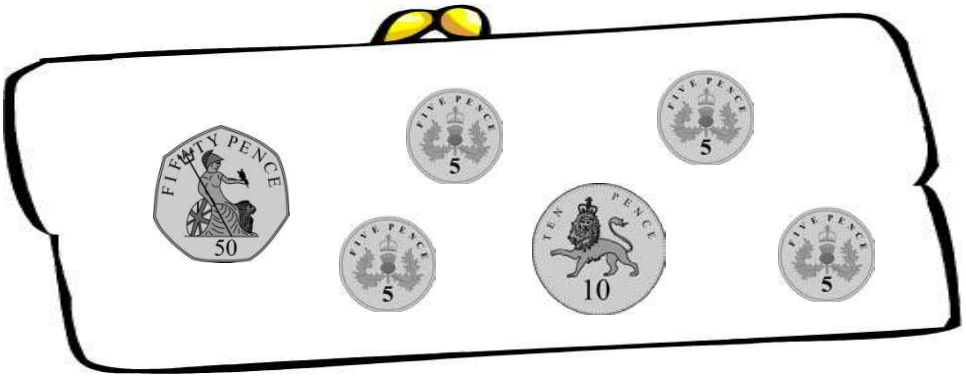

p

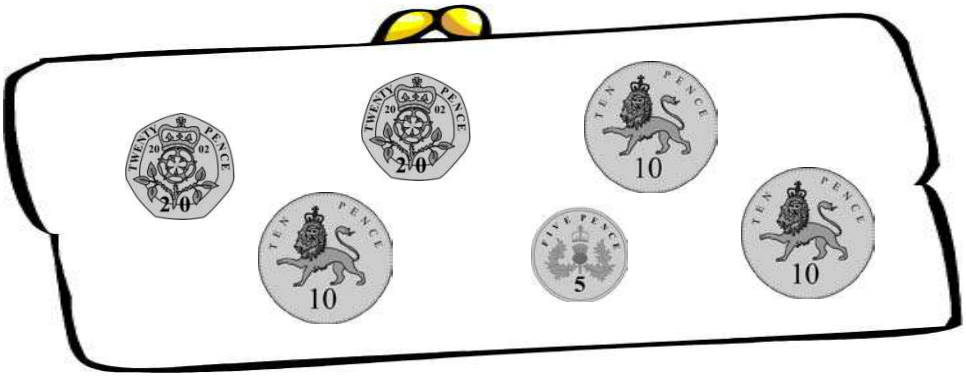

p

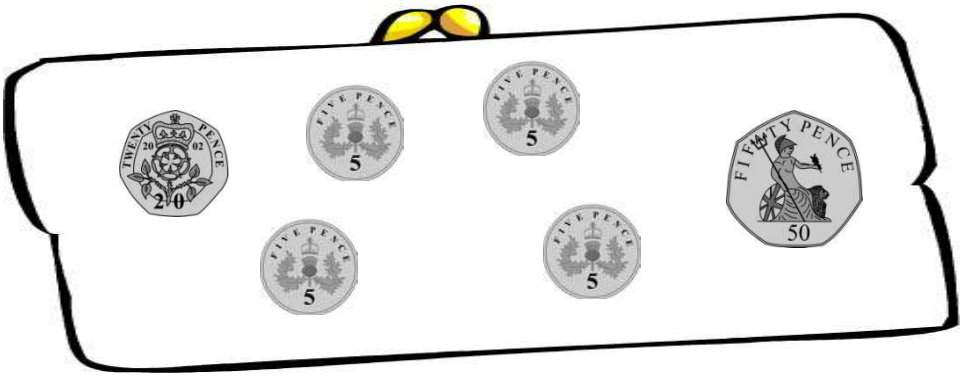

p

Count the money in each purse.

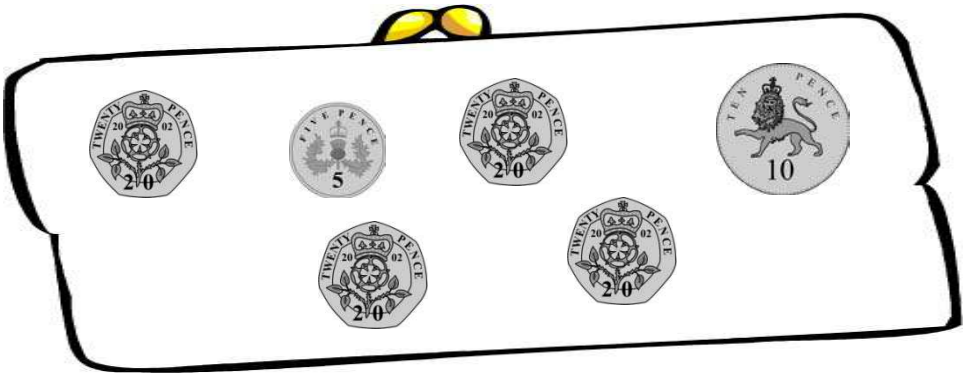

p

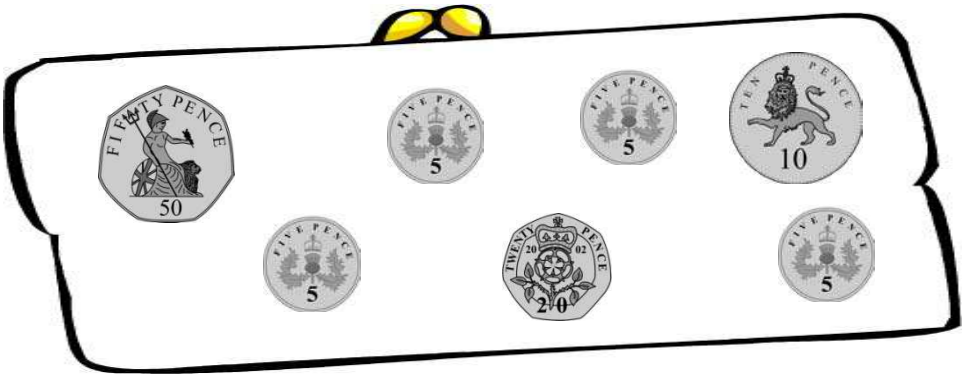

p

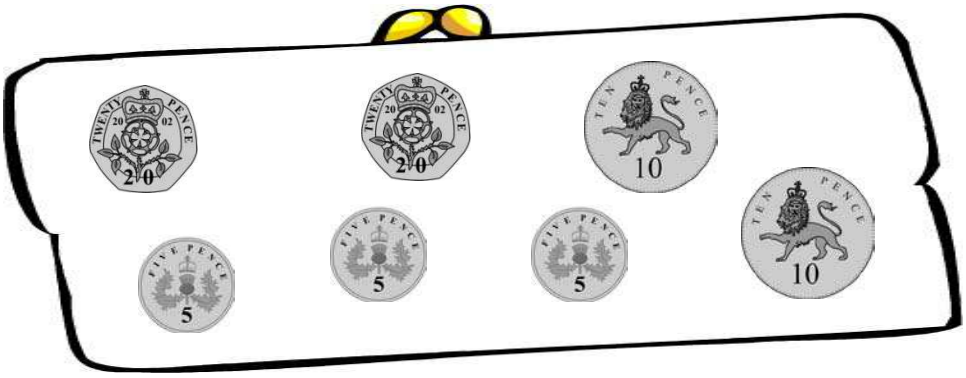

p

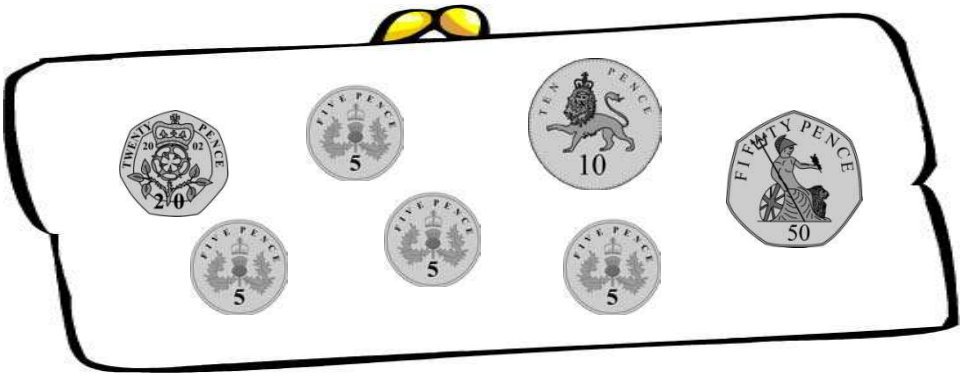

p

Answers

Page 1

1. 75p 2. 75p 3. 35p 4. 65p

Page 2

1. 90p 2. 75p 3. 90p 4. 70p

Page 3

1. 90p 2. 80p 3. 75p 4. 90p

Page 4

1. 95p 2. 100p or £1 3. 75p 4. 100p or £1